Name: _____

Preschool

Addition

Adding one more

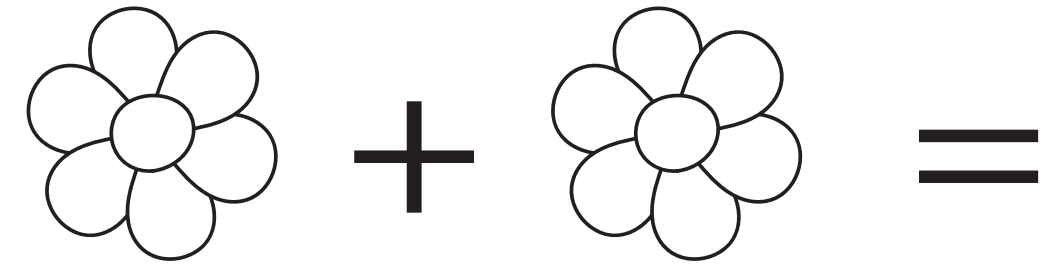

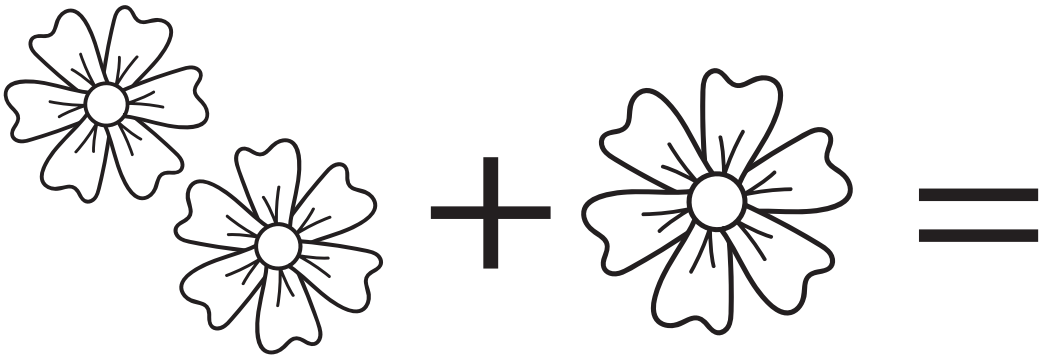

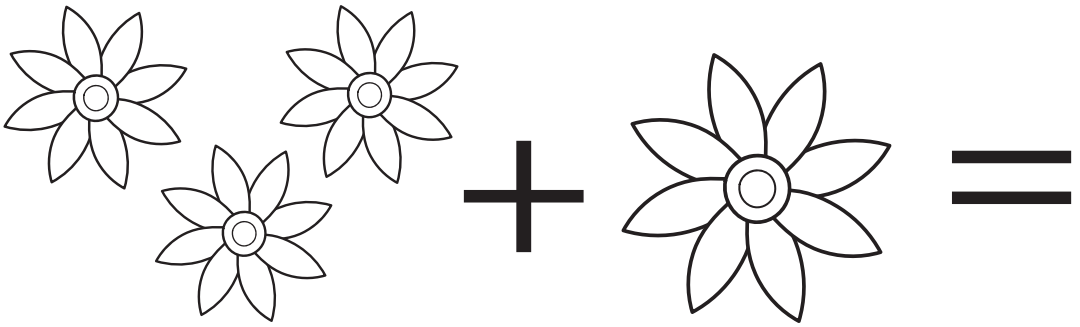

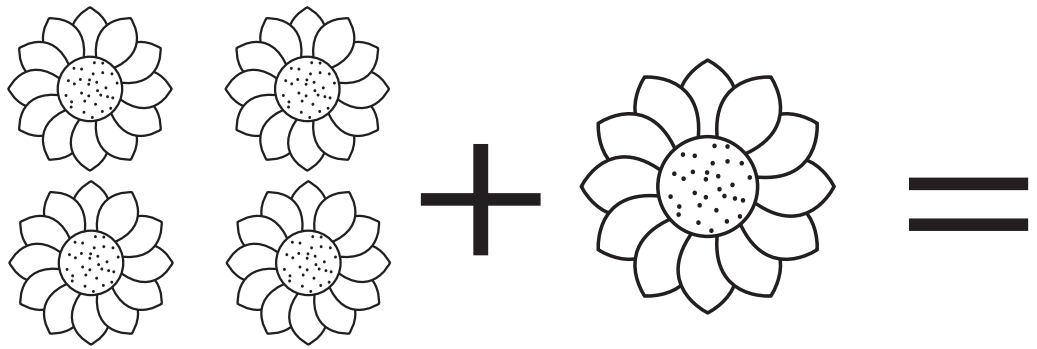

Directions: Count the pictures and add them together.

©PlanesAndBalloons.com. For personal, non-commercial use only.

Name: _____

Preschool

Addition

Adding to 5

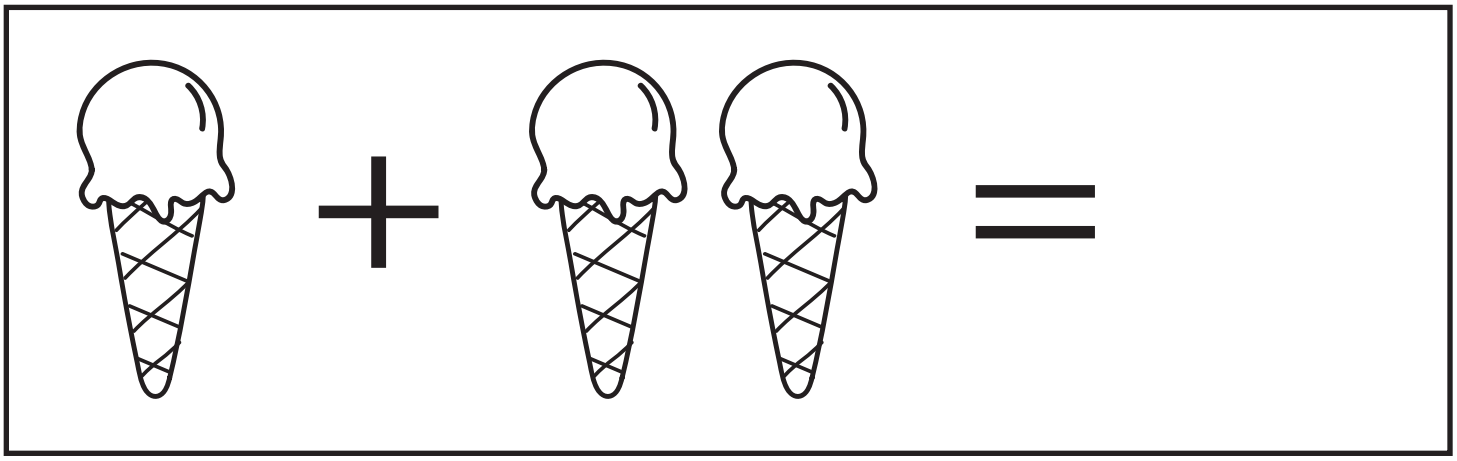

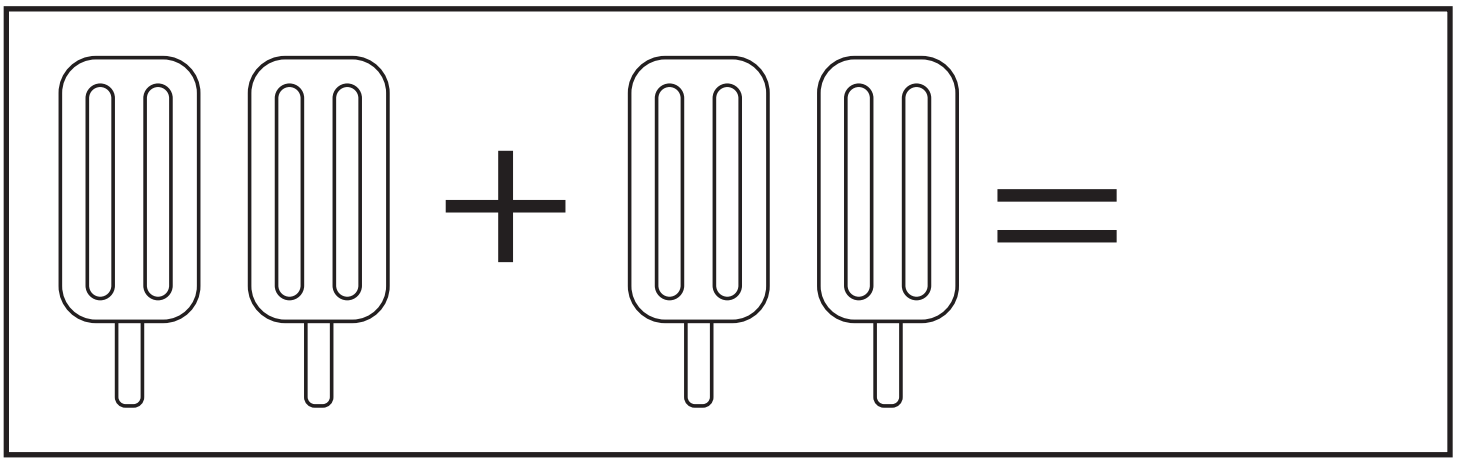

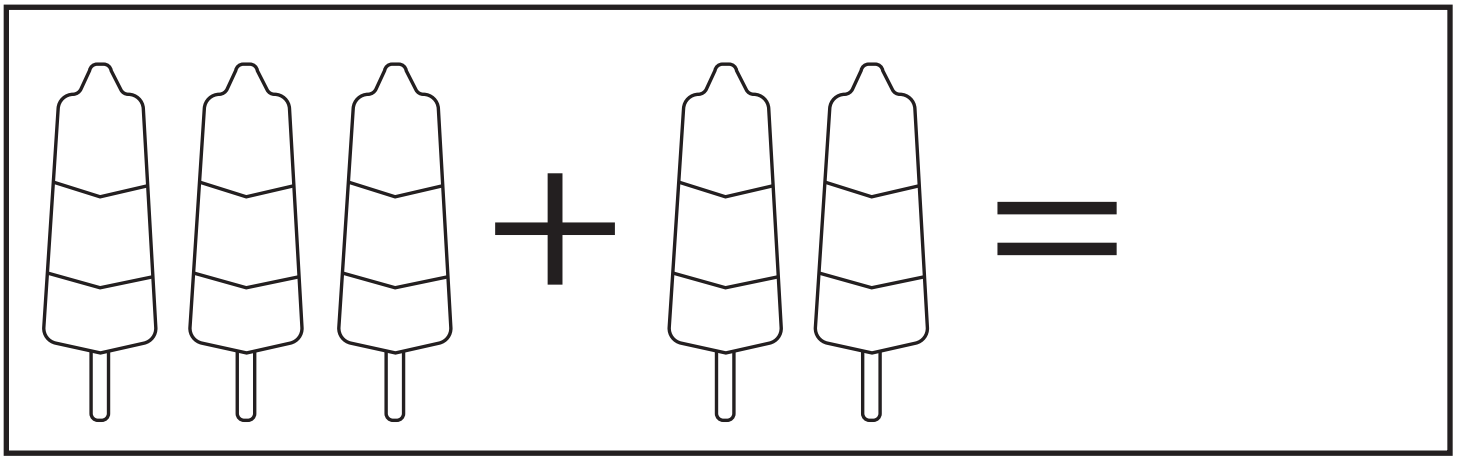

Directions: Count the pictures and add them together.

©PlanesAndBalloons.com. For personal, non-commercial use only.

Addition to 5

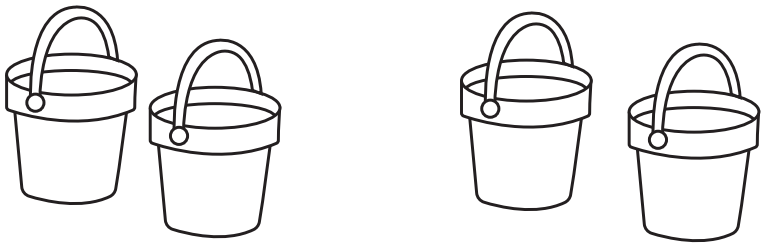

2 + 2 =

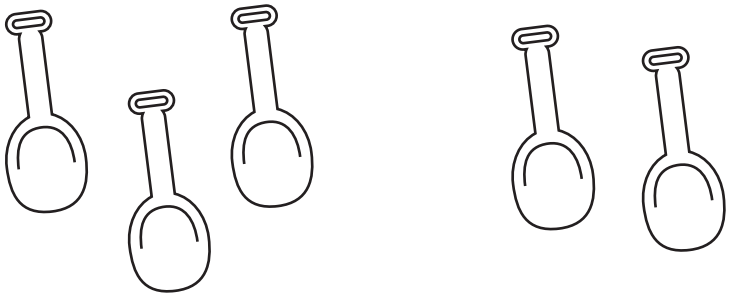

3 + 2 =

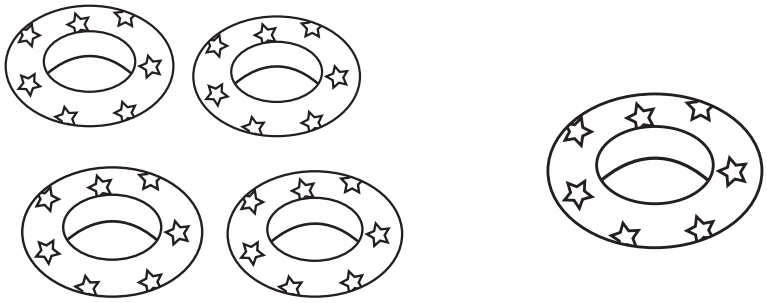

4 + 1 =

©PlanesAndBalloons.com. For personal, non-commercial use only.

Addition to 5

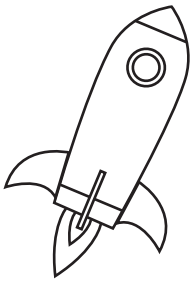
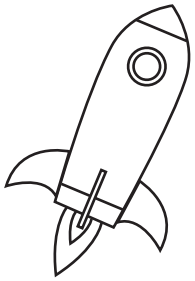

1 + 1 = ____

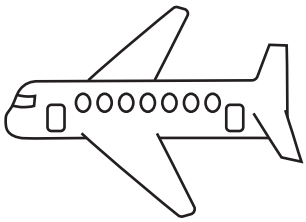
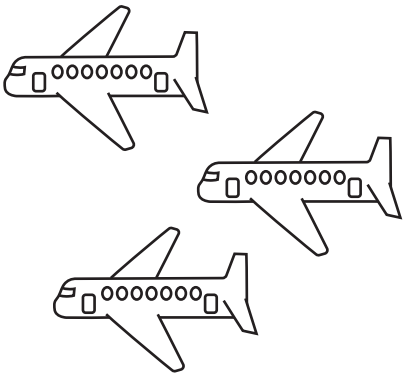

1 + 3 = ____

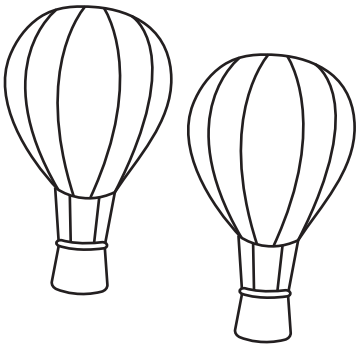
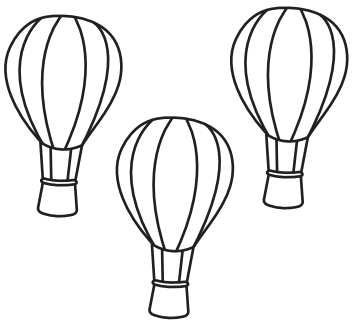

2 + 3 = ____

©PlanesAndBalloons.com. For personal, non-commercial use only.

Addition to 5

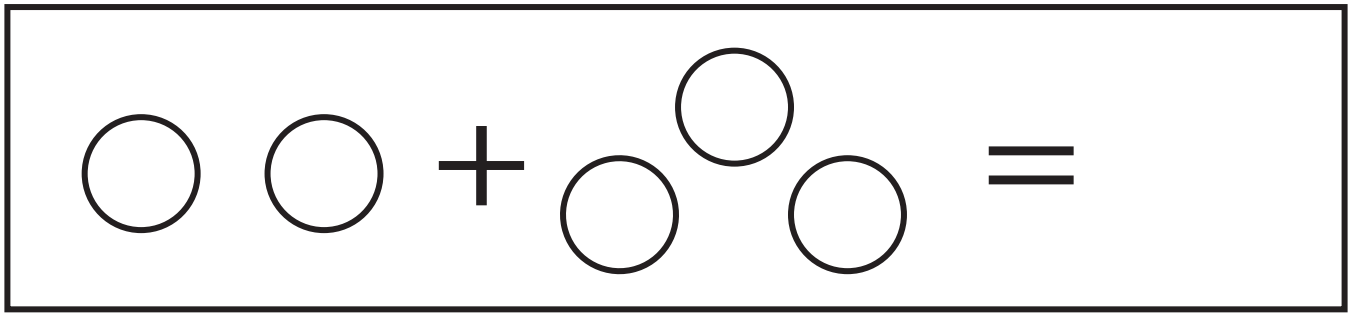

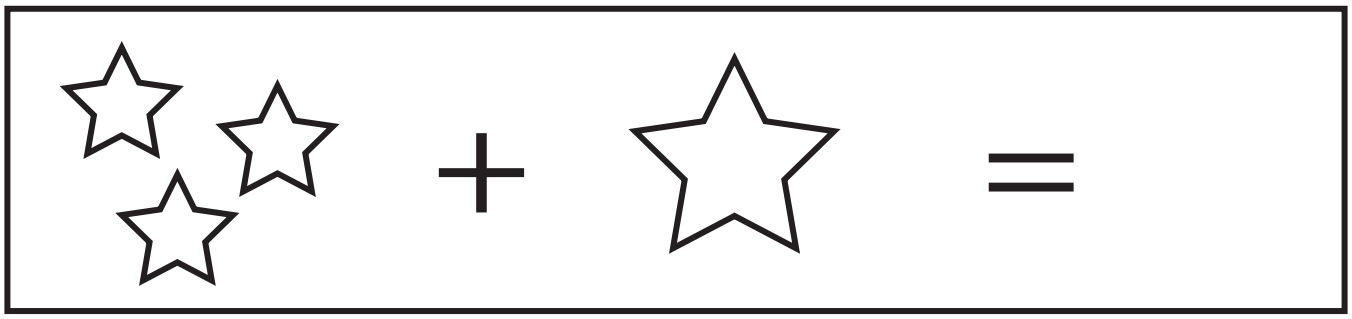

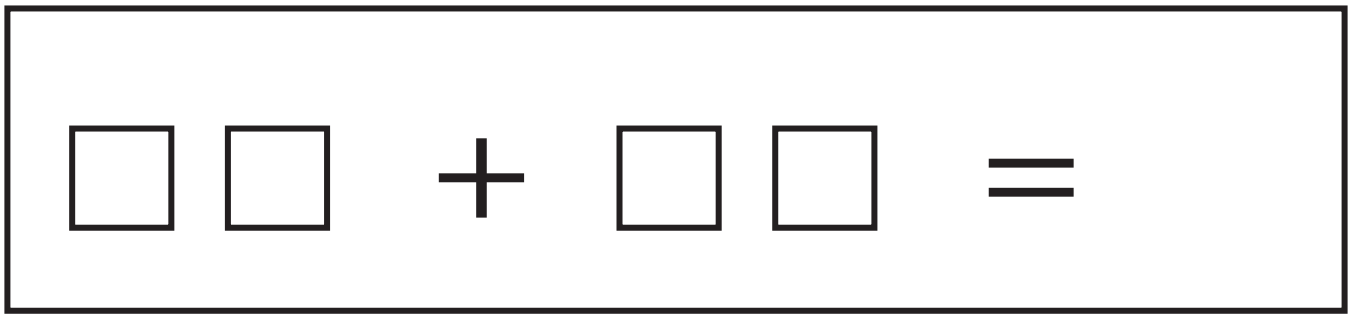

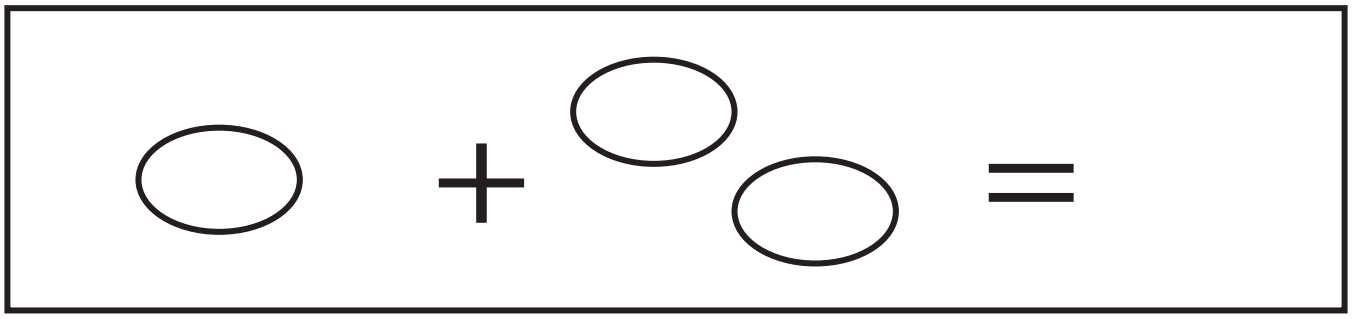

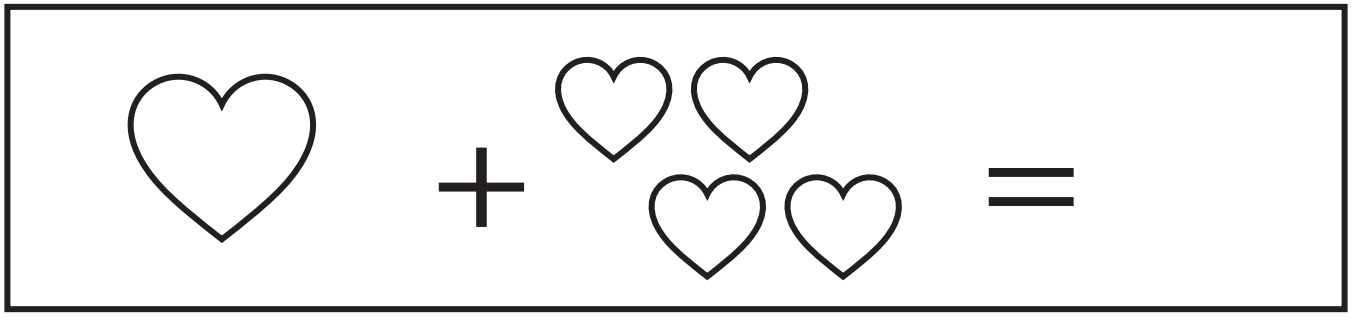

©PlanesAndBalloons.com. For personal, non-commercial use only.

Name: _____

Preschool

Addition

Adding one more

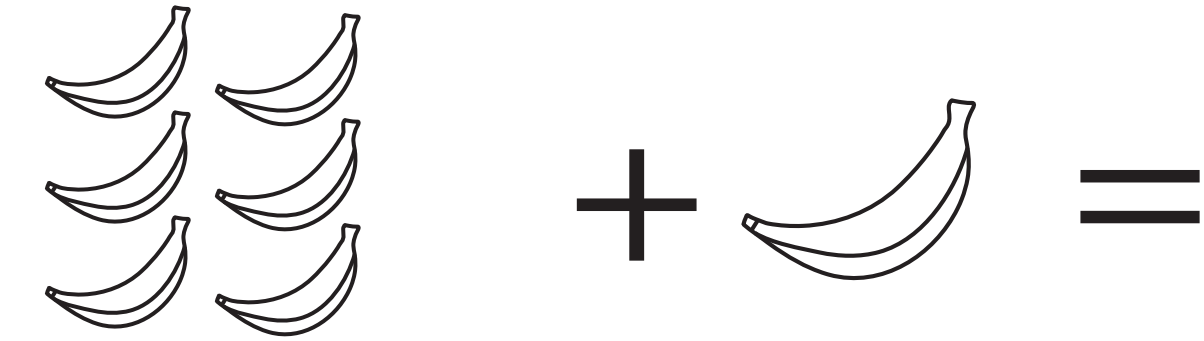

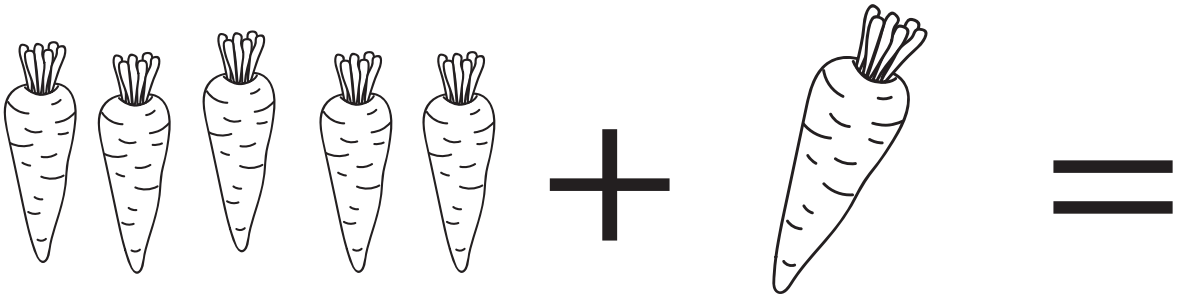

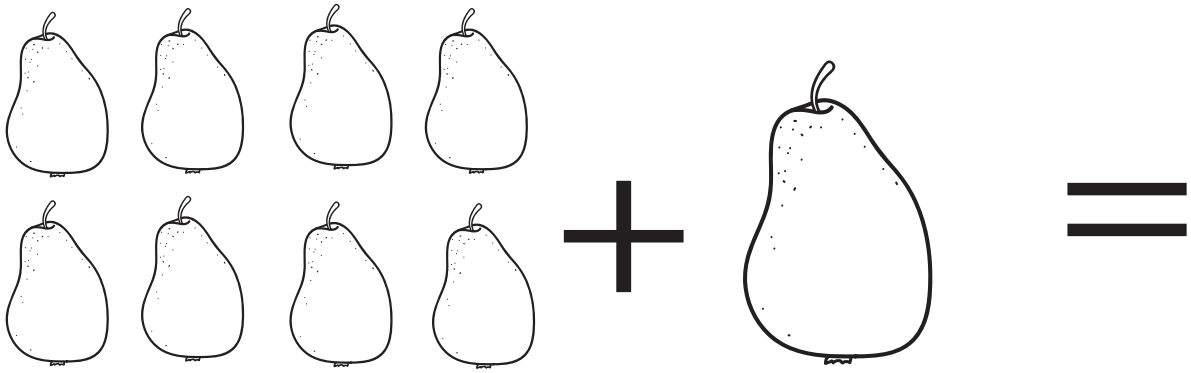

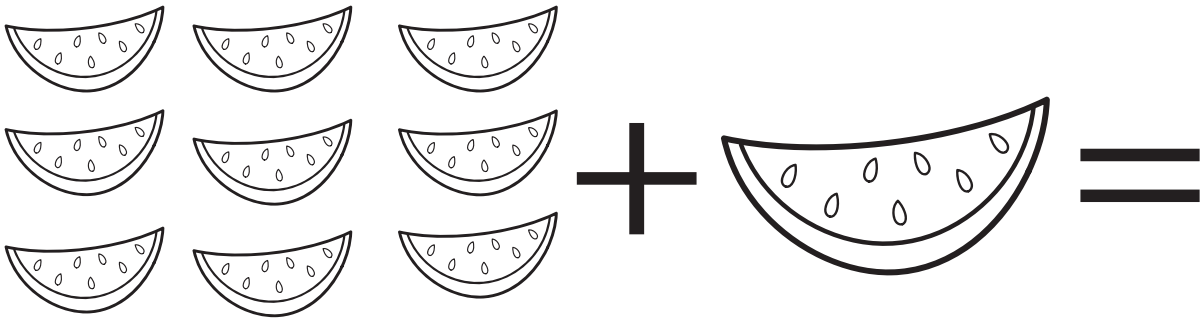

Directions: Count the pictures and add them together.

©PlanesAndBalloons.com. For personal, non-commercial use only.

Name: _____

Preschool

Addition

Adding to 10

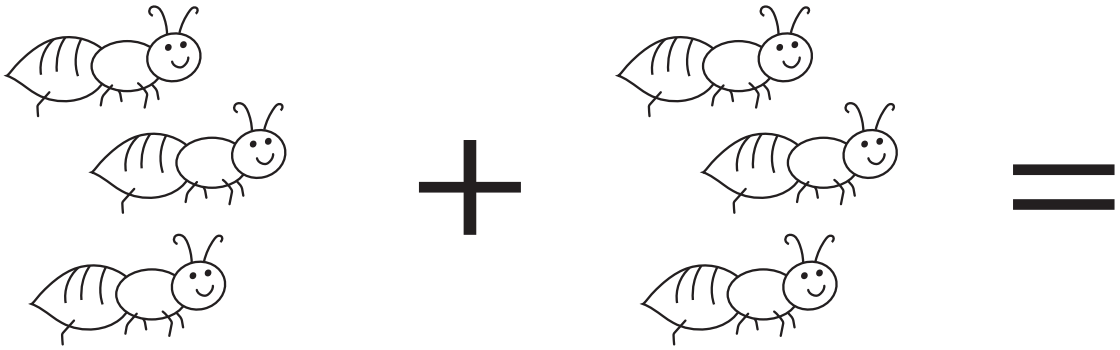

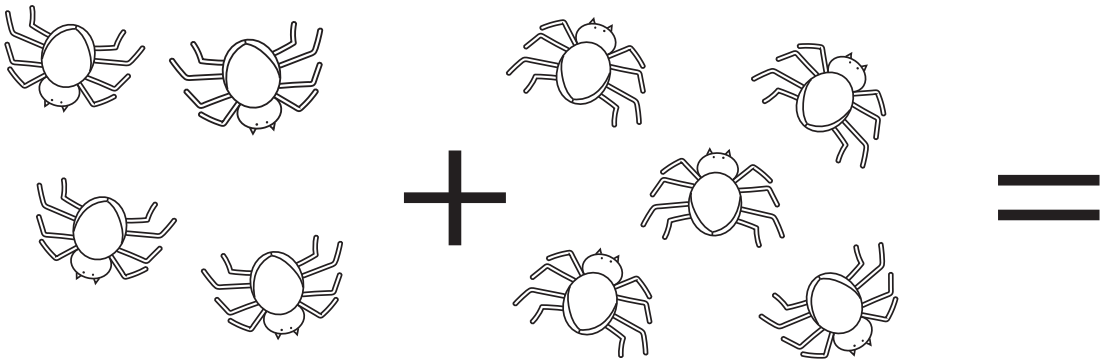

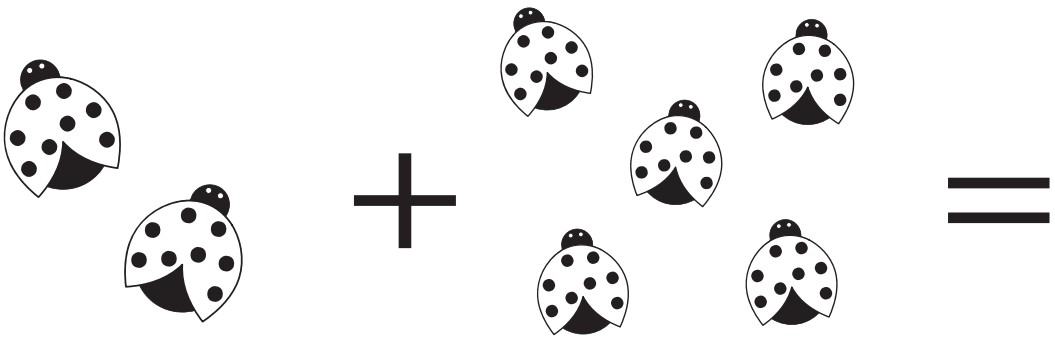

Directions: Count the pictures and add them together.

©PlanesAndBalloons.com. For personal, non-commercial use only.

Addition to 10

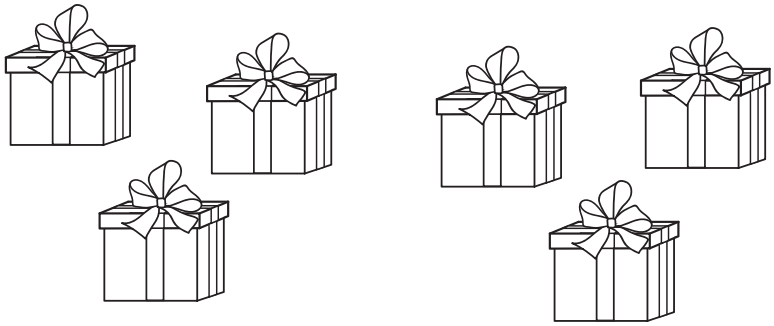

3 + 3 = _____

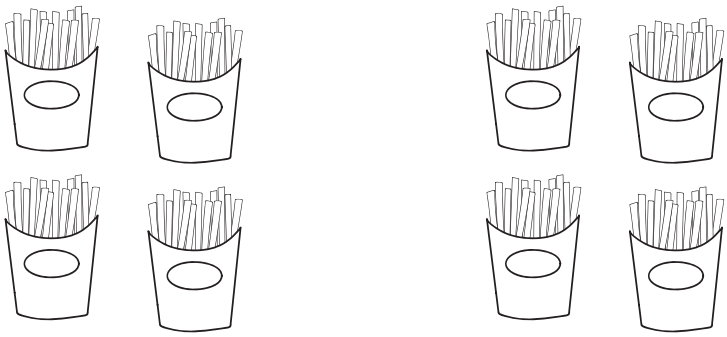

4 + 4 = _____

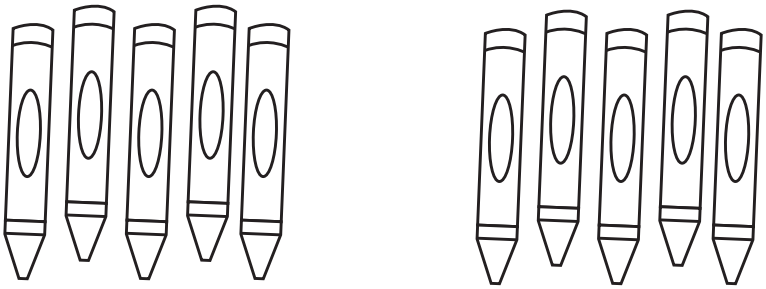

5 + 5 = _____

©PlanesAndBalloons.com. For personal, non-commercial use only.

Addition to 10

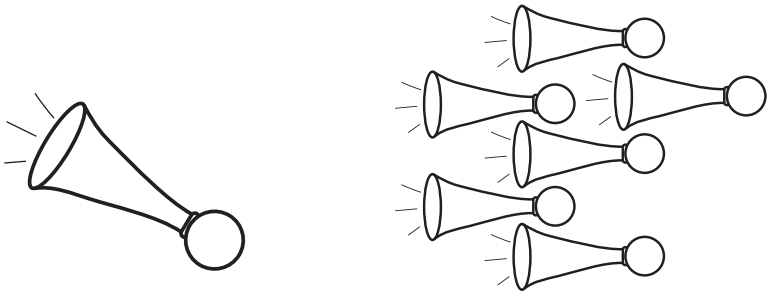

1 + 6 = _____

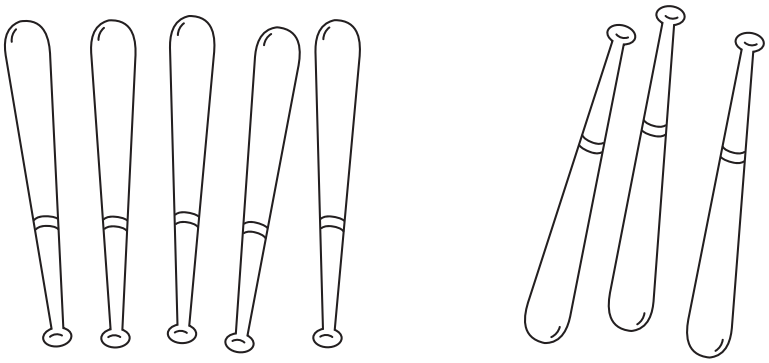

5 + 3 = _____

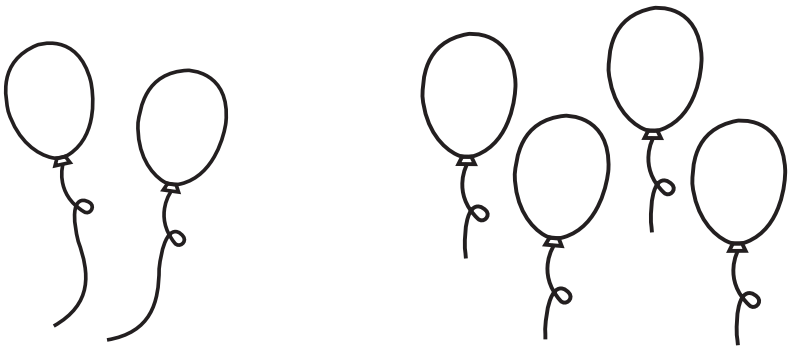

2 + 4 = _____

©PlanesAndBalloons.com. For personal, non-commercial use only.

Addition to 10

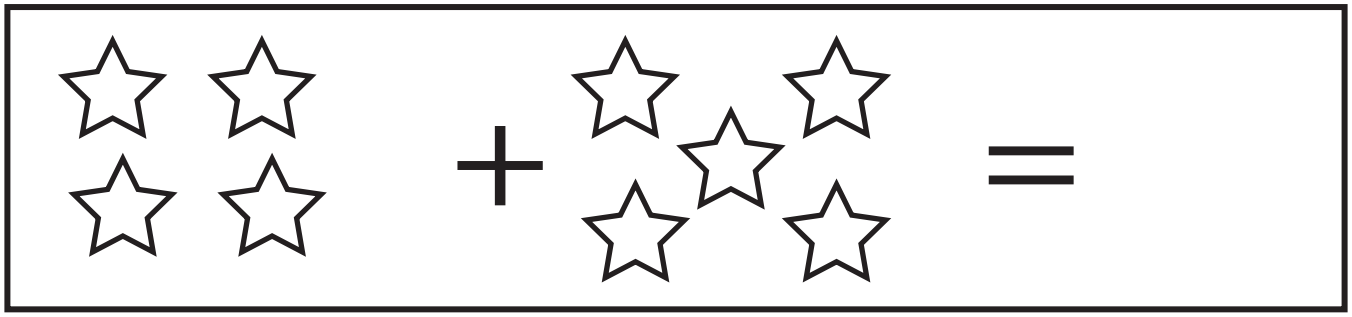

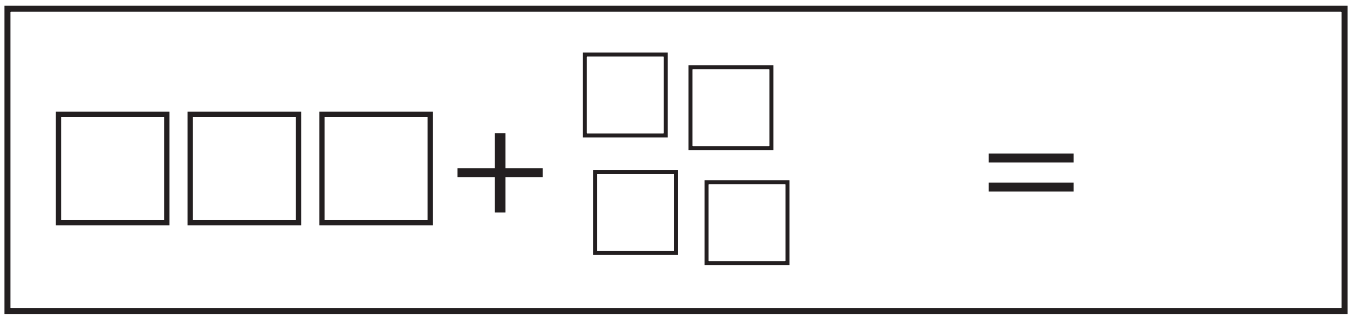

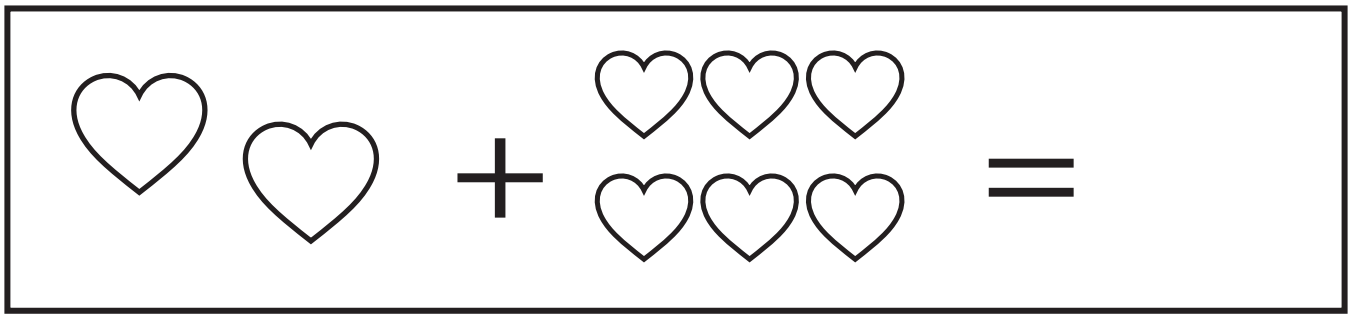

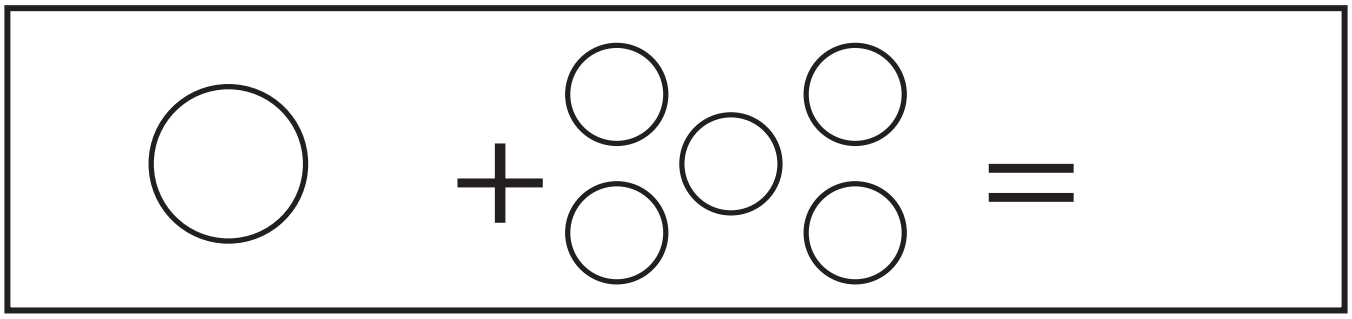

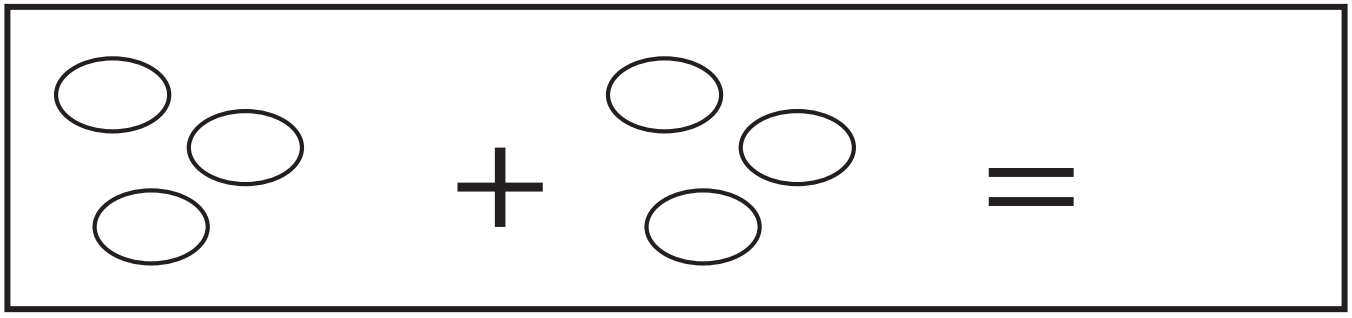

©PlanesAndBalloons.com. For personal, non-commercial use only.