Thank you for downloading
these subtraction worksheets.

This printable is for personal and classroom
use ONLY.

Please, do NOT redistribute or resell
this printable set in any way.

The images and printable are a
property of PlanesAndBalloons.com

©PlanesAndBalloons.com

Name: _____

SPRING SUBTRACTION

Directions: Use the picture to write the subtraction sentences.

Example:

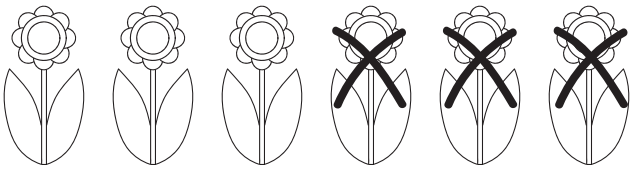

6 – 3 = 3

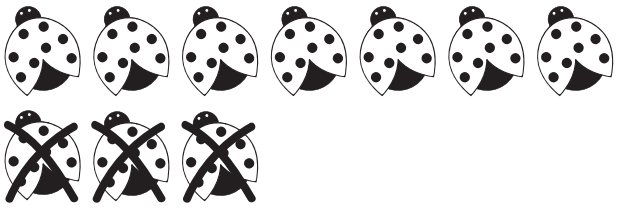

___ – ___ = ___

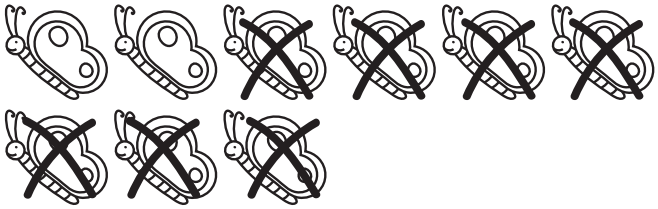

___ – ___ = ___

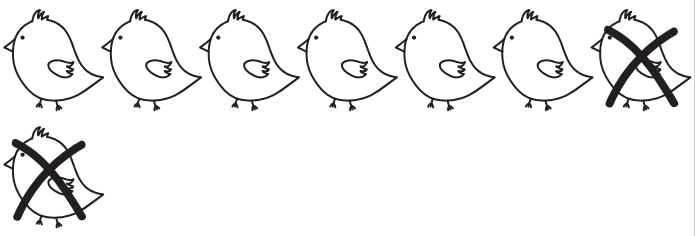

___ – ___ = ___

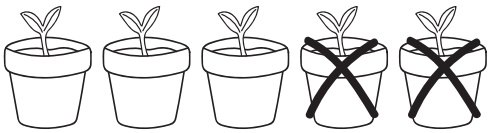

___ – ___ = ___

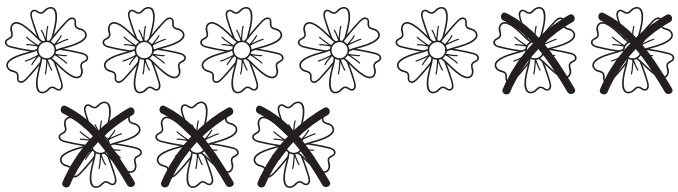

___ – ___ = ___

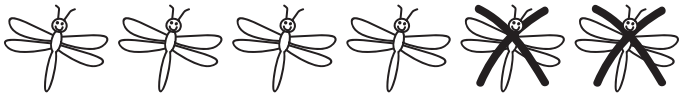

___ – ___ = ___

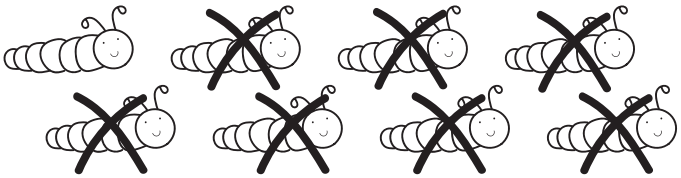

___ – ___ = ___

©PlanesAndBalloons.com. For personal, non-commercial use only.

Name: _____

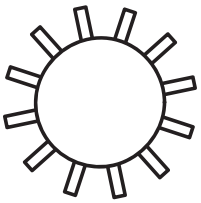

SPRING SUBTRACTION

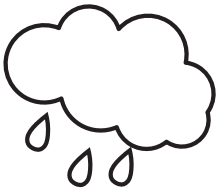

Directions: Cross out the pictures to solve the problems.

Example:

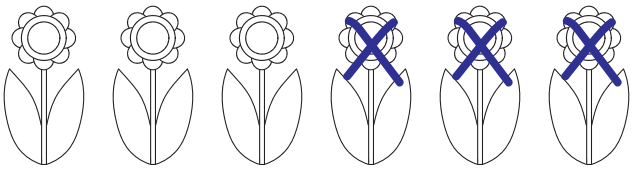

6 – 3 = 3

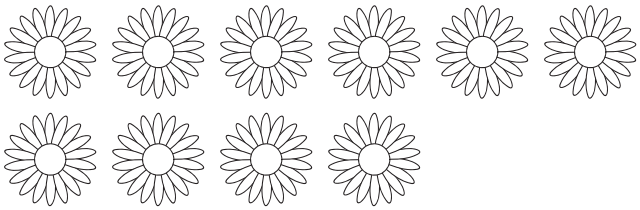

10 – 8 = ____

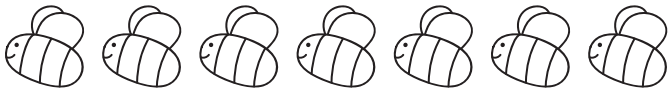

7 – 5 = ____

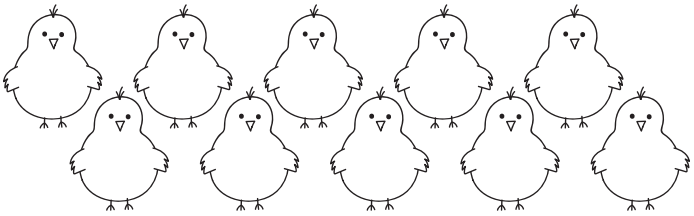

10 – 6 = ____

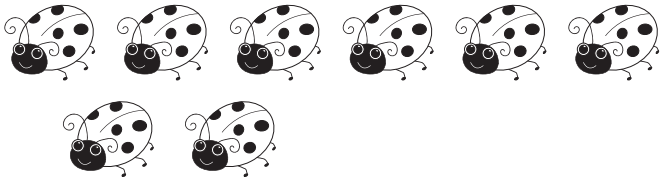

8 – 3 = ____

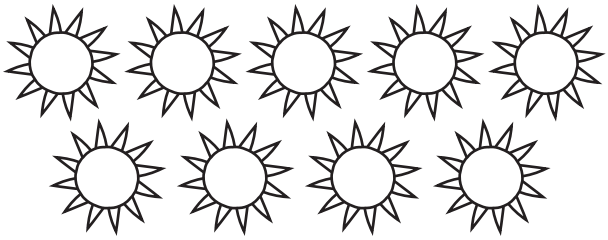

9 – 3 = ____

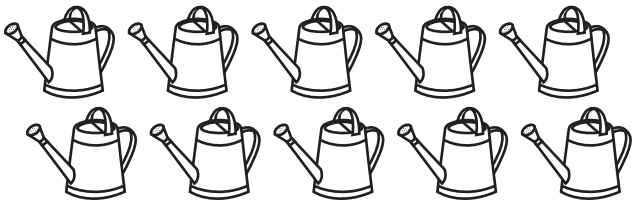

10 – 3 = ____

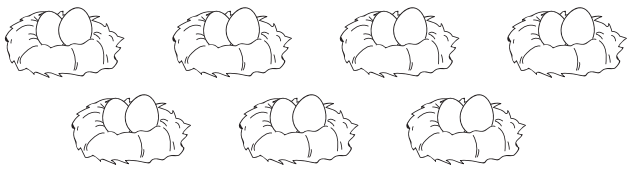

7 – 4 = ____

©PlanesAndBalloons.com. For personal, non-commercial use only.